→ Textbook 2B p128

Making patterns with 2D shapes

1 Show the repeating part of each pattern.

The first one has been done for you.

a) 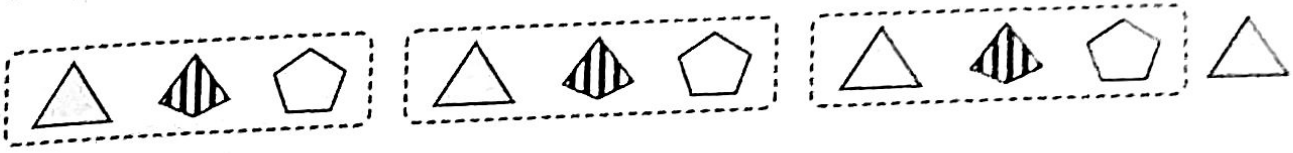

b) 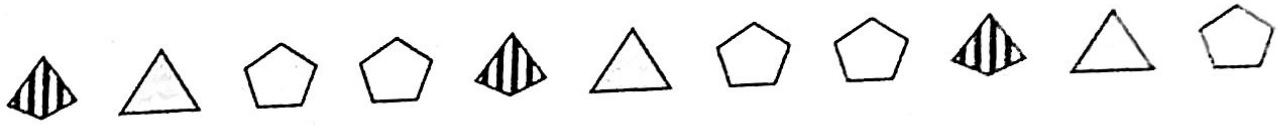

c) 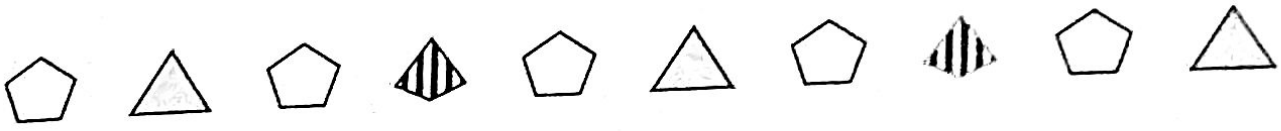

d) 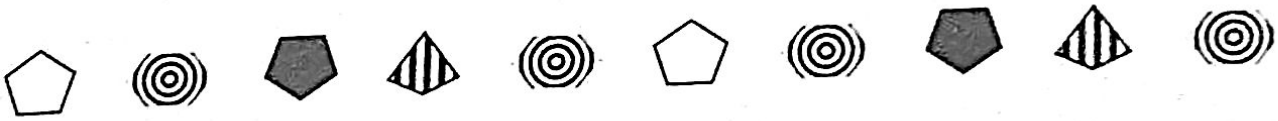

2 Circle the shapes that complete the patterns.

a) 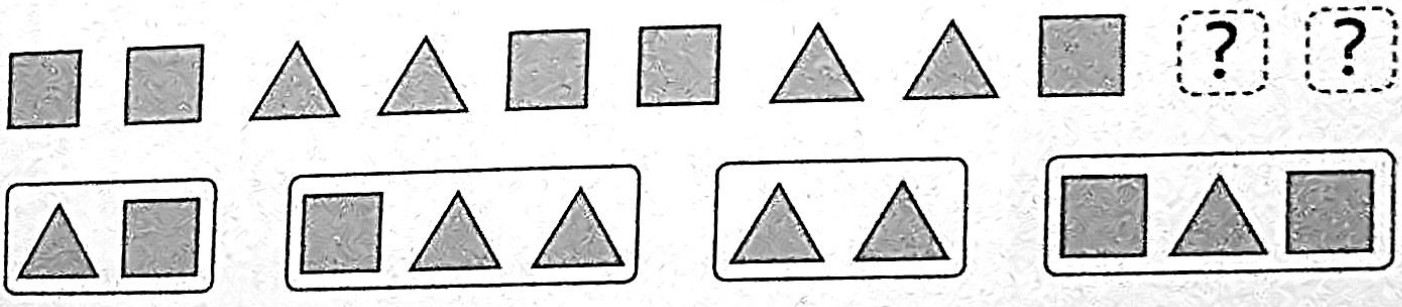

b) 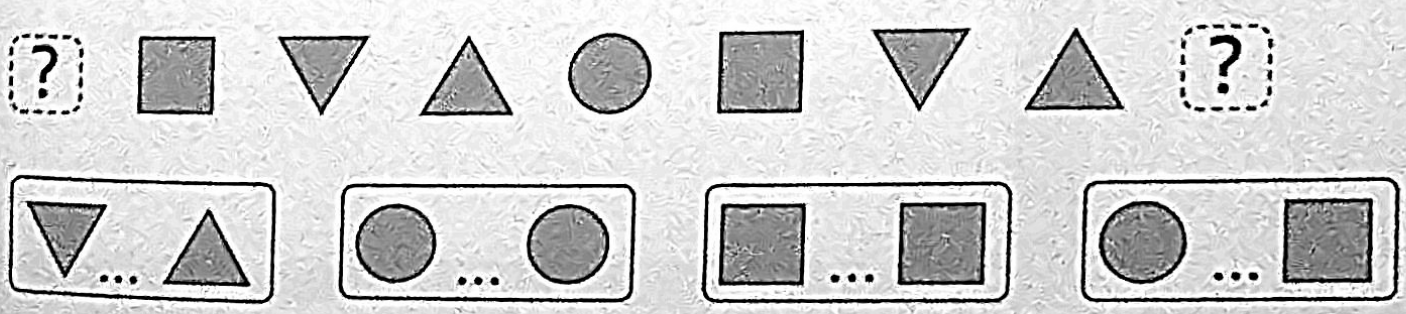

3

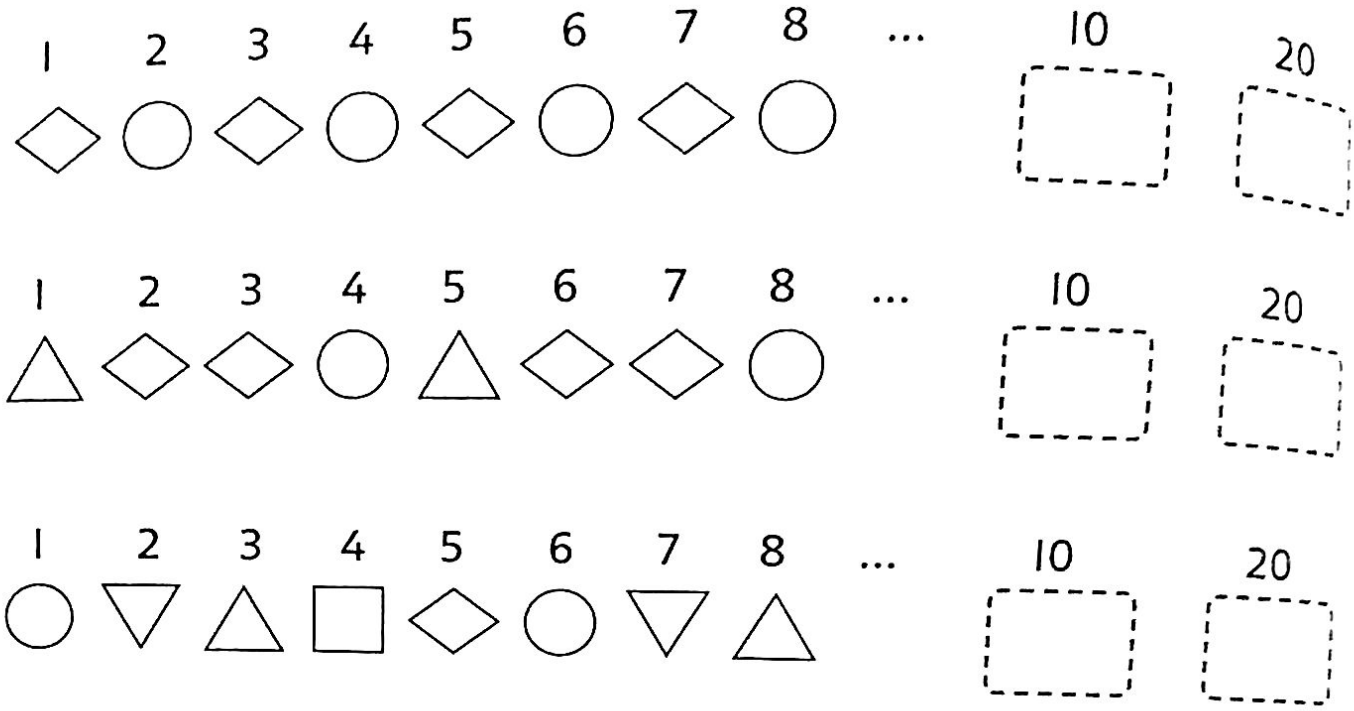

Draw the shapes that would be in 10th position and 20th position for each pattern.

4

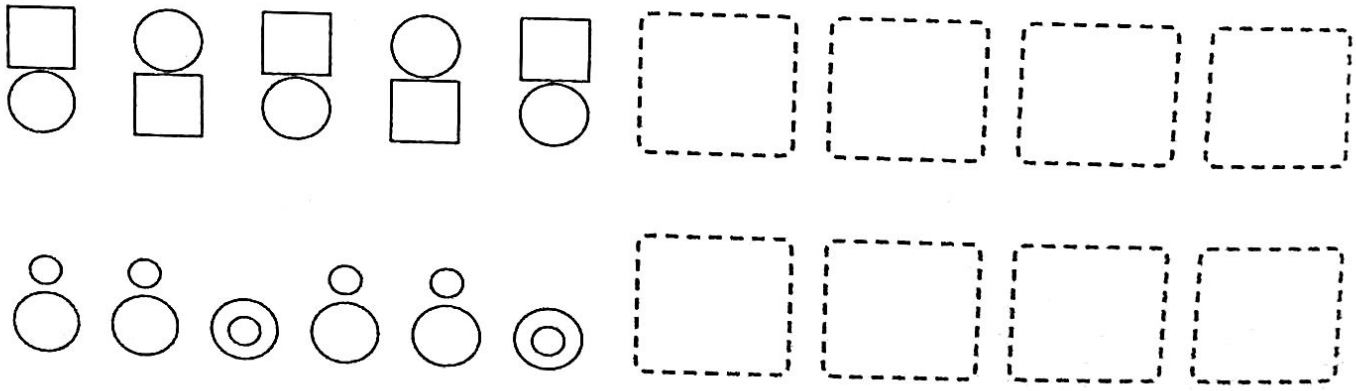

Draw the next four shapes.

5 Complete these grids by following the patterns.

CHALLENGE

a)

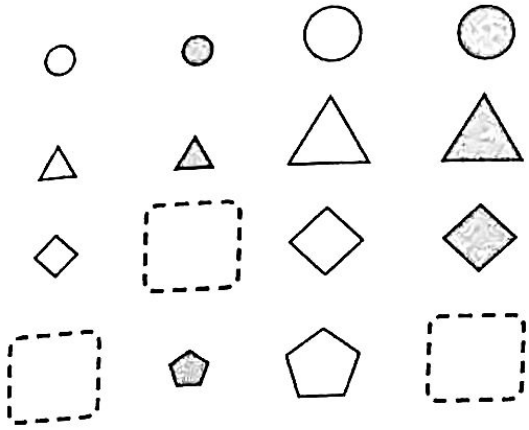

b)

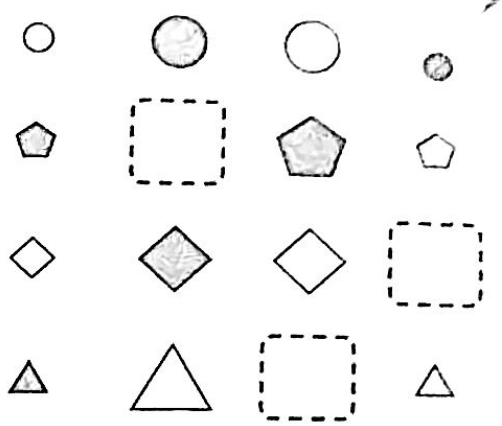

Reflect

Design your own pattern question for this game.

1 2 3 4 5 6 7 8 9 10

Complete the pattern using one of these options.

A: _____ C: _____

B: _____ D: _____