Describing turns

1 Stick the descriptions in the correct place in the table.

Before	Description	After
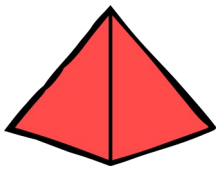		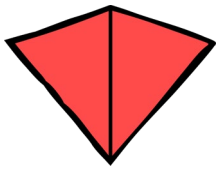
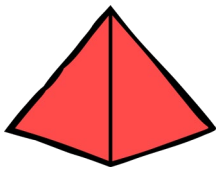		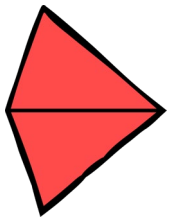
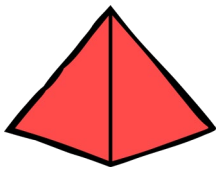		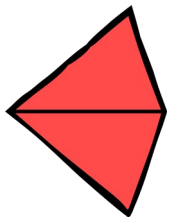

Turned a quarter turn anticlockwise.

Turned a quarter turn clockwise.

Turned a half turn anticlockwise.

© Primary Stars Education

Describing turns

1 Describe the turns each time by circling the correct answer.

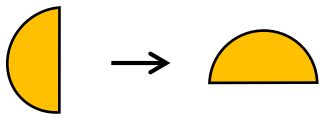	The shape has made a **quarter** / **half** turn **clockwise** / **anticlockwise**.
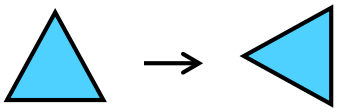	The shape has made a **full** / **quarter** turn **clockwise** / **anticlockwise**.
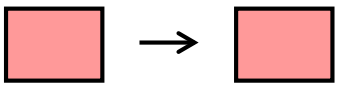	The shape has made a **half** / **quarter** turn **clockwise** / **anticlockwise**.
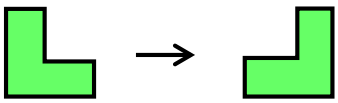	The shape has made a **quarter** / **half** turn **clockwise** / **anticlockwise**.

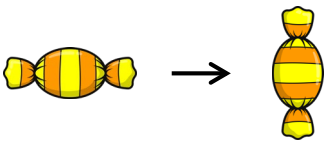	The object has made a **quarter** / **half** turn **clockwise** / **anticlockwise**.
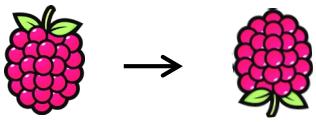	The object has made a **half** / **full** turn **clockwise** / **anticlockwise**.
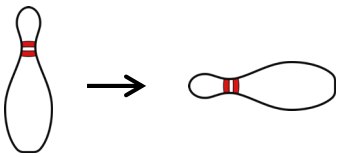	The object has made a **full** / **quarter** turn **clockwise** / **anticlockwise**.
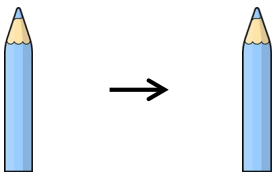	The frame has made a **full** / **half** turn **clockwise** / **anticlockwise**.

© Primary Stars Education

Describing turns

1 Stick the descriptions in the correct place in the table.

Before	Description	After
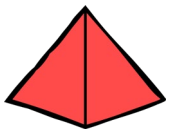		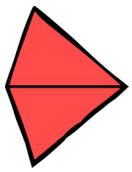
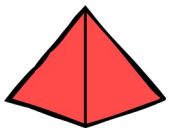		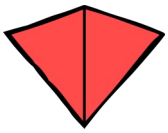
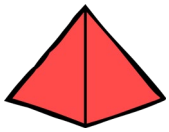		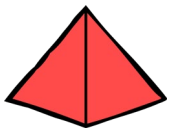
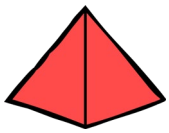		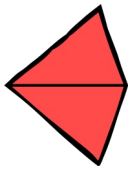

Turned a quarter turn anticlockwise.

Turned a full turn anticlockwise.

Turned a half turn clockwise.

Turned a quarter turn clockwise.

© Primary Stars Education

Describing turns

1 Complete the sentences to describe the turns each time.

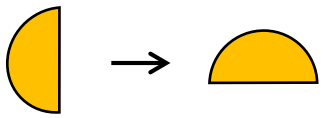	The shape has made a _____ turn _____.
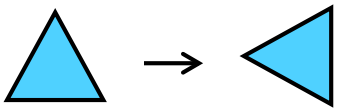	The shape has made a _____ turn _____.
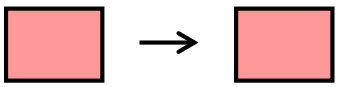	The shape has made a _____ turn _____.
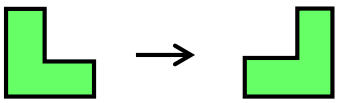	The shape has made a _____ turn _____.

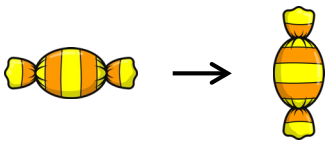	The object has made a _____ turn _____.
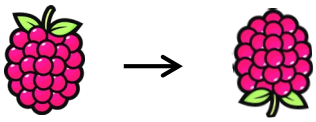	The object has made a _____ turn _____.
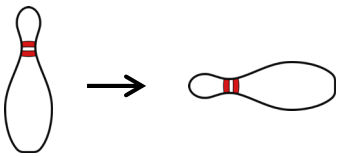	The object has made a _____ turn _____.
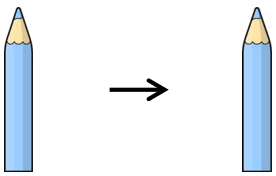	The object has made a _____ turn _____.

© Primary Stars Education

Describing turns

1 Stick the descriptions in the correct place in the table.

Before	Description	After
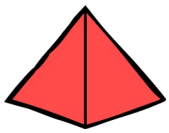		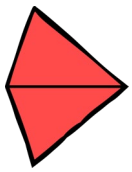
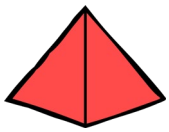		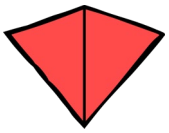
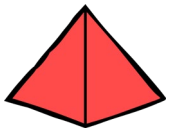		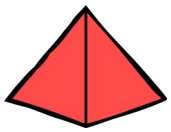
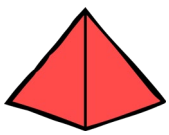		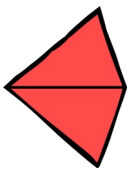

Turned a _____ turn anticlockwise.

Turned a full turn _____.

Turned a _____ turn clockwise.

Turned a quarter turn _____.

© Primary Stars Education

Describing turns

1 Describe how the shapes and objects have been turned each time.

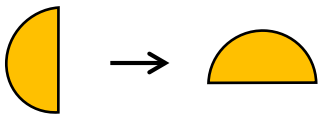	
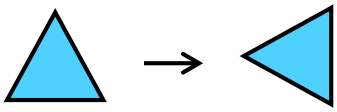	
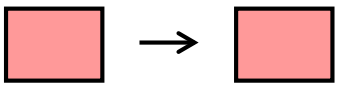	
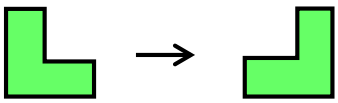	

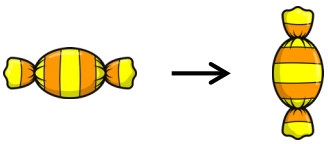	
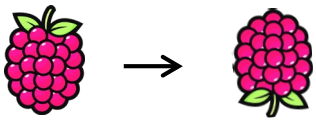	
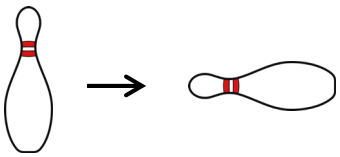	
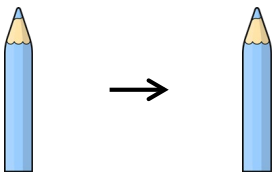	

© Primary Stars Education

Answers

To avoid wasting paper & ink, please do not print this page.

© Primary Stars Education

Describing turns

1 Stick the descriptions in the correct place in the table.

Before	Description	After
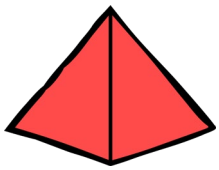	Turned a half turn anticlockwise	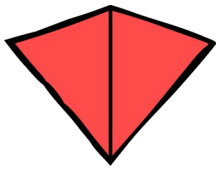
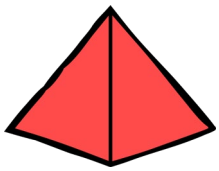	Turned a quarter turn clockwise	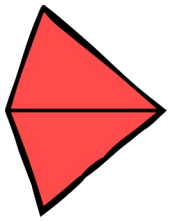
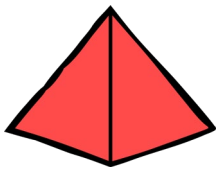	Turned a quarter turn anticlockwise	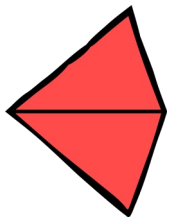

Turned a quarter turn anticlockwise.

Turned a quarter turn clockwise.

Turned a half turn anticlockwise.

© Primary Stars Education

Describing turns

1 Describe the turns each time by circling the correct answer.

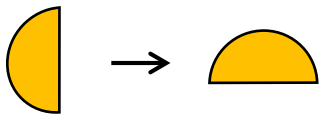	The shape has made a **quarter** / **half** turn **clockwise** / **anticlockwise**.
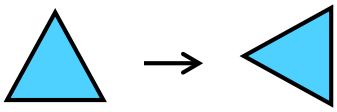	The shape has made a **full** / **quarter** turn **clockwise** / **anticlockwise**.
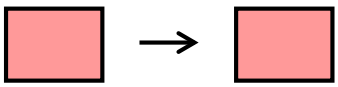	The shape has made a **half** / **quarter** turn **clockwise** / **anticlockwise**. Either answer
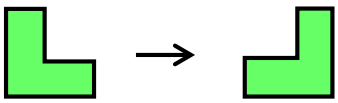	The shape has made a **quarter** / **half** turn **clockwise** / **anticlockwise**.

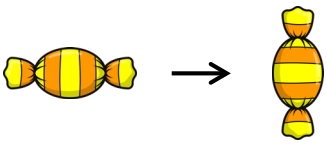	The object has made a **quarter** / **half** turn **clockwise** / **anticlockwise**. Either answer
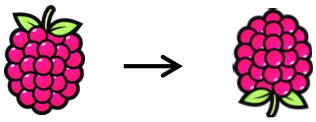	The object has made a **half** / **full** turn **clockwise** / **anticlockwise**. Either answer
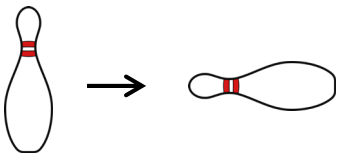	The object has made a **full** / **quarter** turn **clockwise** / **anticlockwise**.
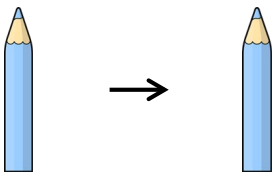	The frame has made a **full** / **half** turn **clockwise** / **anticlockwise**. Either answer

© Primary Stars Education

Describing turns

1 Stick the descriptions in the correct place in the table.

Before	Description	After
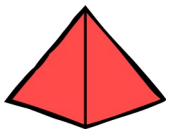	Turned a quarter turn clockwise.	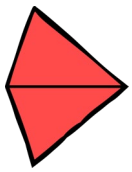
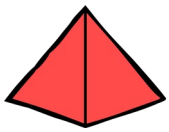	Turned a half turn clockwise.	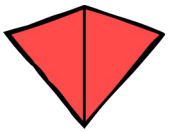
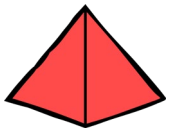	Turned a full turn anticlockwise.	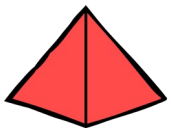
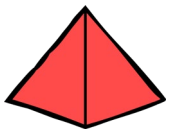	Turned a quarter turn anticlockwise.	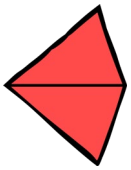

Turned a quarter turn anticlockwise.

Turned a full turn anticlockwise.

Turned a half turn clockwise.

Turned a quarter turn clockwise.

© Primary Stars Education

Describing turns

1 Complete the sentences to describe the turns each time.

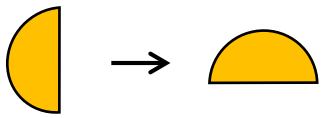	The shape has made a **quarter** turn **clockwise**.
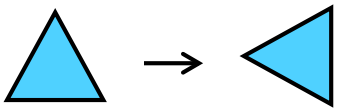	The shape has made a **quarter** turn **anticlockwise**.
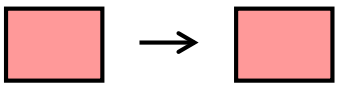	The shape has made a **half** turn **clockwise / anticlockwise**.
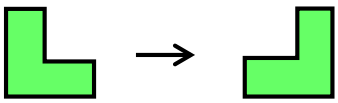	The shape has made a **quarter** turn **anticlockwise**.

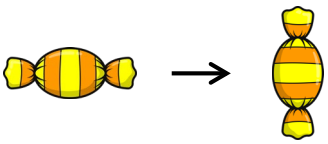	The object has made a **quarter** turn **clockwise / anticlockwise**.
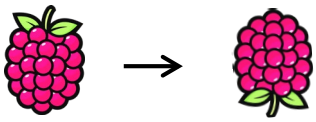	The object has made a **half** turn **clockwise / anticlockwise**.
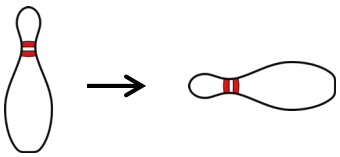	The object has made a **quarter** turn **anticlockwise**.
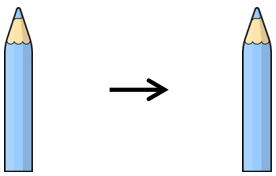	The object has made a **full** turn **clockwise / anticlockwise**.

© Primary Stars Education

Describing turns

1 Stick the descriptions in the correct place in the table.

Before	Description	After
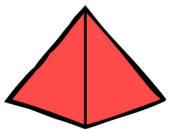	Turned a quarter turn clockwise.	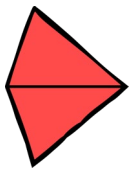
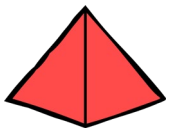	Turned a half turn clockwise.	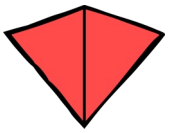
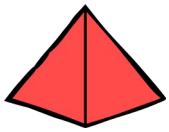	Turned a full turn anticlockwise.	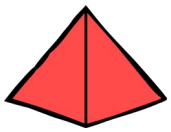
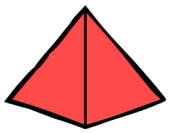	Turned a quarter turn anticlockwise.	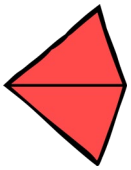

Turned a quarter turn anticlockwise.

Turned a full turn clockwise or anticlockwise.

Turned a half turn clockwise.

Turned a quarter turn clockwise.

© Primary Stars Education

Describing turns

1 Describe how the shapes and objects have been turned each time.

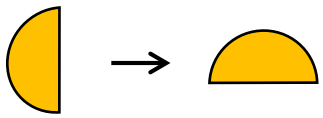	The shape has made a **quarter** turn **clockwise**.
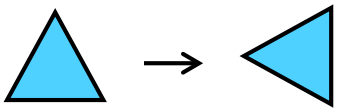	The shape has made a **quarter** turn **anticlockwise**.
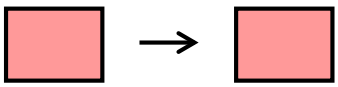	The shape has made a **half** turn **clockwise / anticlockwise**.
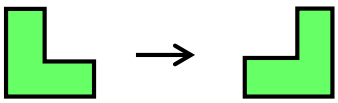	The shape has made a **quarter** turn **anticlockwise**.

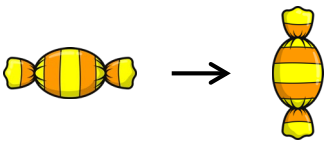	The object has made a **quarter** turn **clockwise / anticlockwise**.
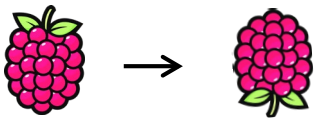	The object has made a **half** turn **clockwise / anticlockwise**.
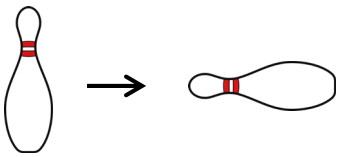	The object has made a **quarter** turn **anticlockwise**.
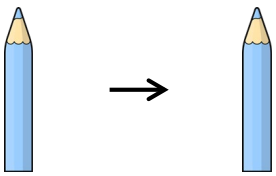	The object has made a **full** turn **clockwise / anticlockwise**.

© Primary Stars Education