→ Textbook 2B p68

Block diagrams

1

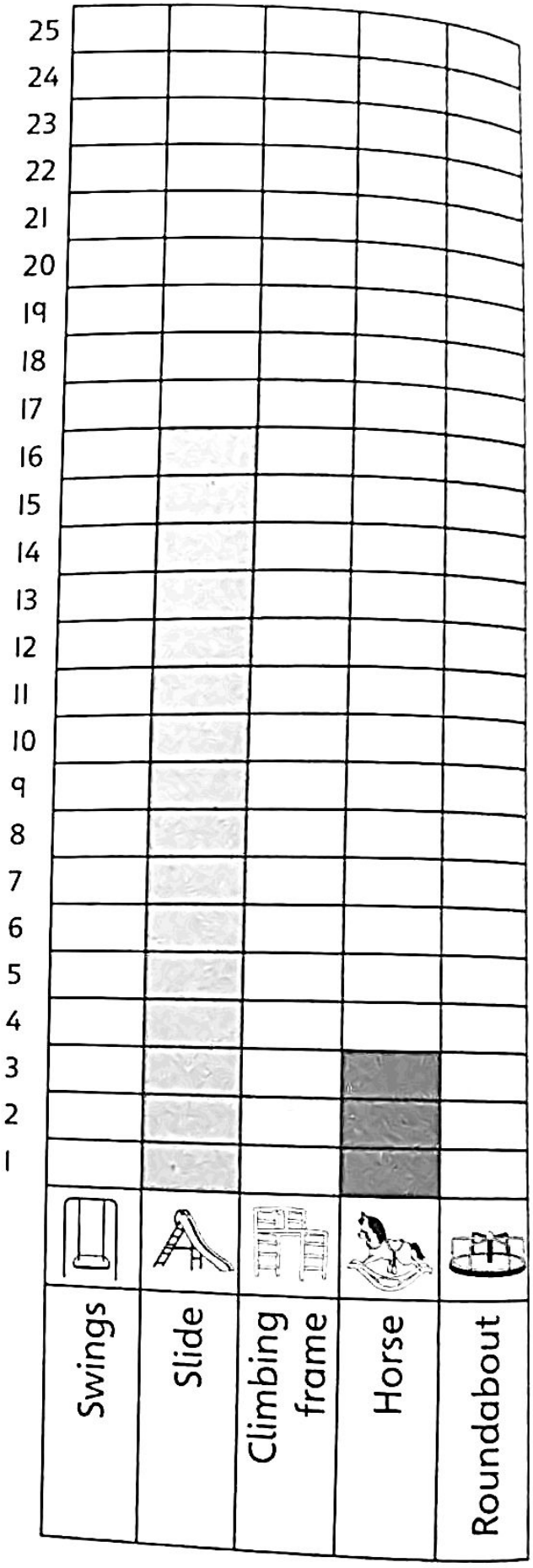

The block diagram shows how many times children played on equipment at the park.

a) Which was the most popular equipment?

_____

b) Which was the least popular equipment?

_____

c) How many times were the 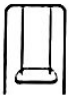 used? ☐

d) How many more times was the 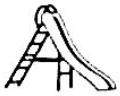 used than the 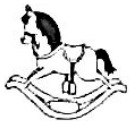 ? ☐

2 Children in Year 2 were asked their favourite fruit.

Use the information to complete the block diagram.

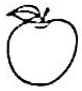 16

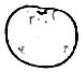 8

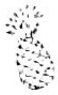 7

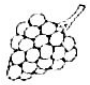 12

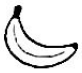 14

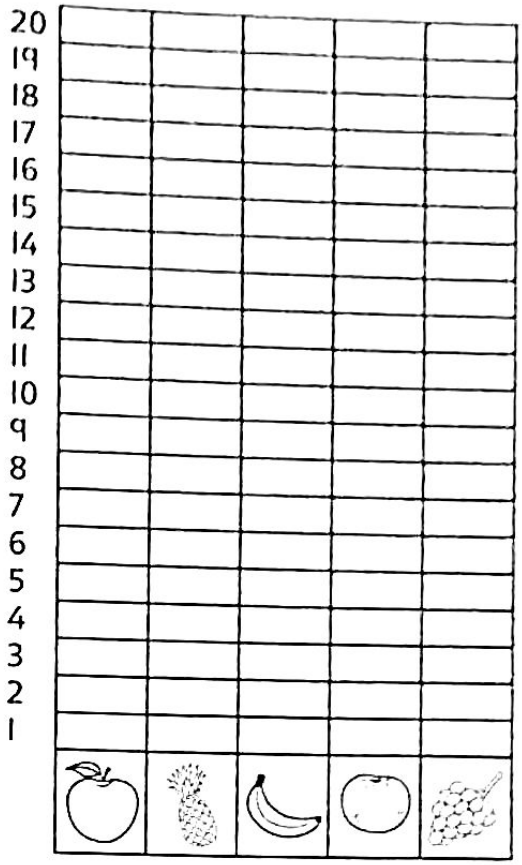

3 Children in Year 2 were asked about their holidays.

a) How many children said 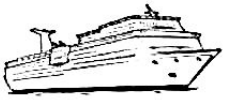 and 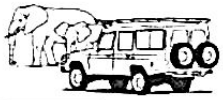

altogether? ☐

b) How many more children said 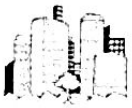 than 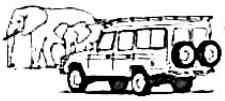 ? ☐

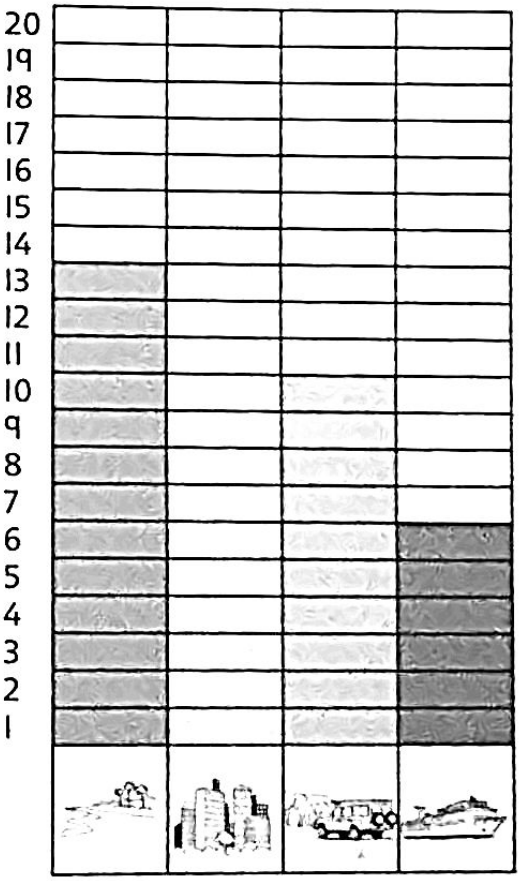

c) Circle the third most popular holiday on the block diagram.

4 What mistakes can you see?

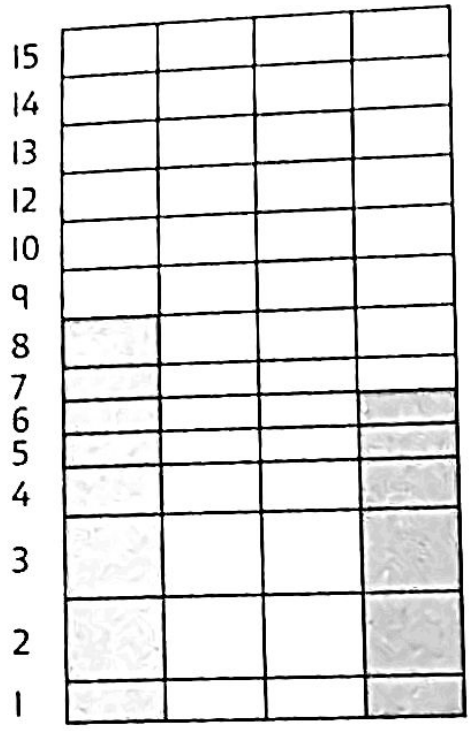

Reflect

Explain why a block diagram would not be a helpful way to represent these numbers.

75 80 27