Key Learning: To weigh and compare the mass of objects in kilograms

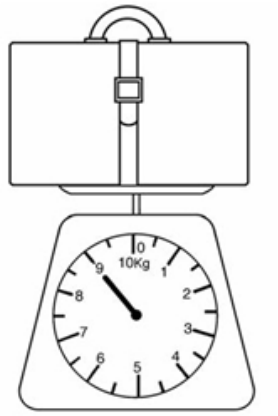

suitcase

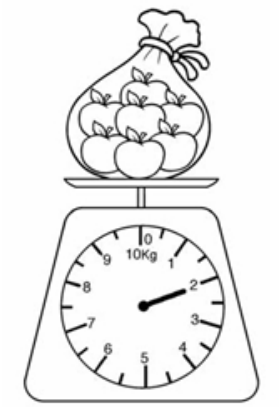

apples

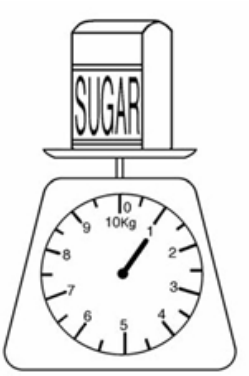

sugar

The mass of the suitcase is ☐ kg.

The mass of the apples is ☐ kg.

The mass of the sugar is ☐ kg.

The weight of the _____ > _____.

The weight of the _____ < _____.

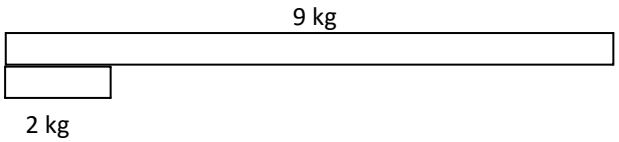

The suitcase is heavier than the apples. How much heavier?

☐ kg

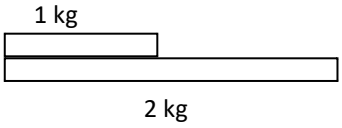

The sugar is lighter than the apples. How much lighter?

☐ kg

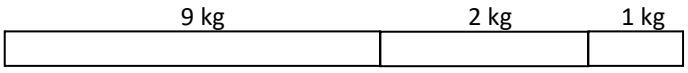

What is the total weight of the suitcase, apples and sugar?

☐ kg

Copyright © Mathematics Mastery 2020