1.

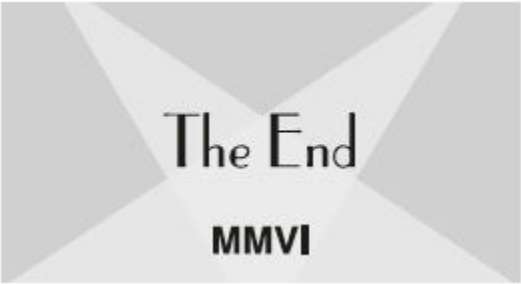

At the end of a film, the year is given in Roman numerals.

Write the year MMVI in **figures**.

1 mark

2. Here is a number written in Roman numerals.

DCCIX

Write the number in figures.

1 mark

3. Write the answers to these calculations in Roman numerals.

One has been done for you.

V + VI = XI

IX + XLV =

XC − XXIV =

2 marks

4. Look at these numbers written in Roman numerals.

One is not written correctly.

Put a cross (✗) on it.

MMCM MCMM MMMC MMCC MCCC

1 mark

5. Here is a number written in Roman numerals.

XXIV

Write the number in figures.

1 mark

6. Here is a number written in Roman numerals.

CXV

Write the number in figures.

1 mark

7. Look at these numbers written in Roman numerals.

MCMVII MMCD MDCCXLIII MMDX

Circle the **largest** number.

What is the value of the **smallest** number?

2 marks

8. Complete the table.

Number	Roman Numerals
LX	60
LXXVI	
XCIII	

2 marks