Mass
Challenge Cards

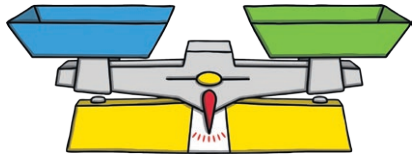

twinkl

1.

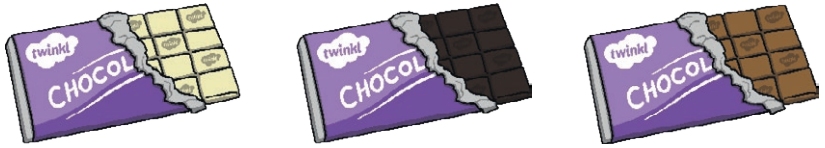

Three different sized blocks of chocolate were weighed on the balance arms. The white chocolate weighed 5 marbles, the dark chocolate weighed 3 marbles and the milk chocolate weighed 7 marbles. Order the chocolates from lightest to heaviest.

twinkl.com

2.

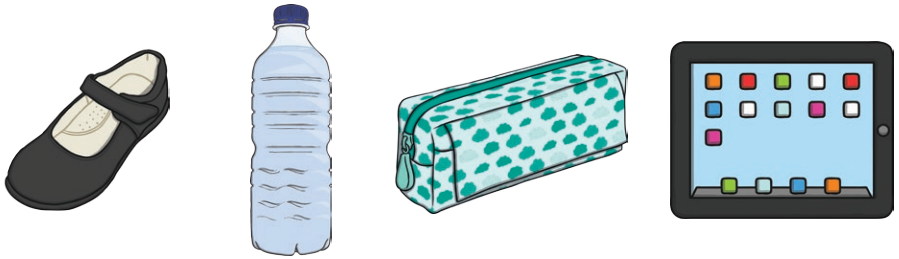

The shoe is heavier than the water bottle. The pencil case is lighter than the water bottle. The tablet is heavier than the shoe. Which item is the heaviest?

twinkl.com

3.

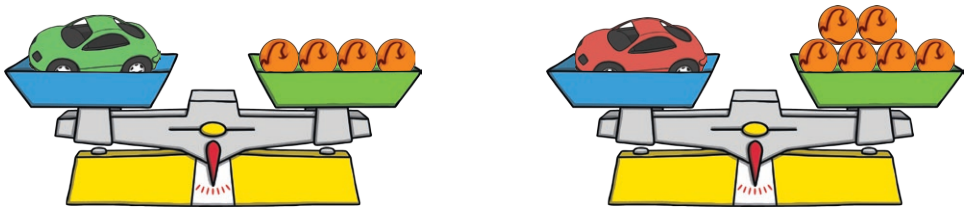

Which toy car is the lightest?

twinkl.com

4.

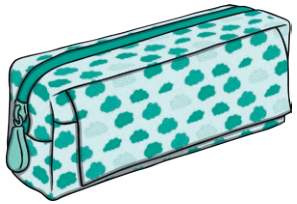

My pencil case balances with 6 marbles, my friends pencil case balances with 2 fewer marbles. How many marbles does it take to balance my friends pencil case?

twinkl.com

5.

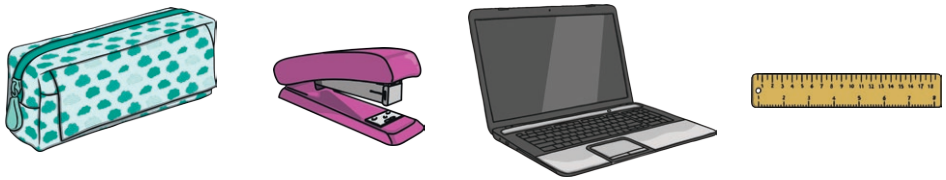

The stapler is lighter than the laptop, but heavier than the ruler. The pencil case is heavier than the stapler, but lighter than the laptop. Order these objects from heaviest to lightest.

twinkl.com

6.

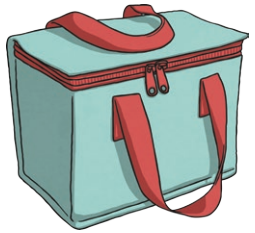

My lunch box balances with 12 marbles, my friend's lunch box balances with 17 marbles. How many more marbles does my friend's lunch box need to balance than my lunch box?

twinkl.com

7.

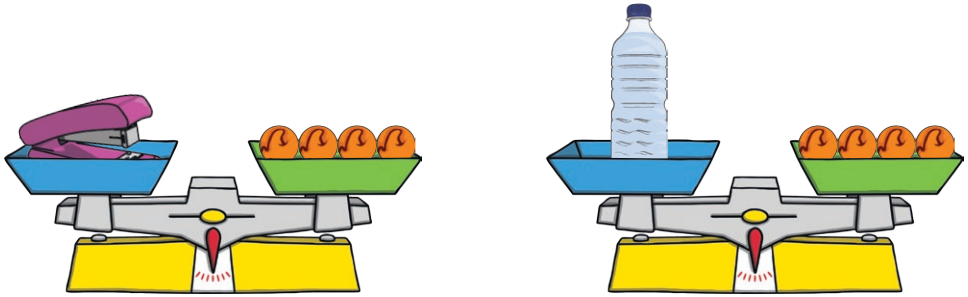

Which words would you put between these two objects; is heavier than, is lighter than, is the same as?

twinkl.com

8.

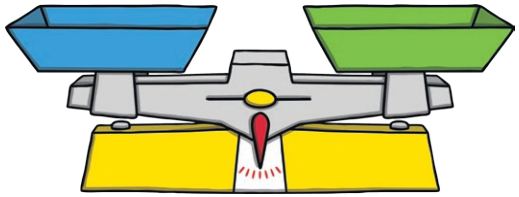

Find 3 items in your room. Find their mass using balance scales and order them from lightest to heaviest.

twinkl.com

Answers

1. Dark chocolate, white chocolate, milk chocolate.
2. The tablet is the heaviest.
3. The green car is the lightest.
4. 4 marbles.
5. Laptop, pencil case, stapler, ruler.
6. The blue book is the heaviest.
7. 5 more marbles.
8. is the same as.
9. Answers will vary.

twinkl.com