# Describing turns

1 Stick the descriptions in the correct place in the table.

| Before | Description | After |
|---|---|---|
| 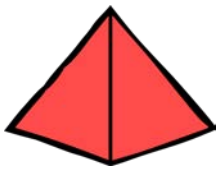 | | 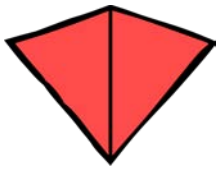 |
| 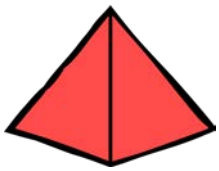 | | 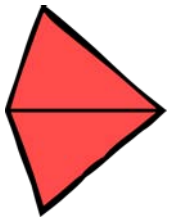 |
| 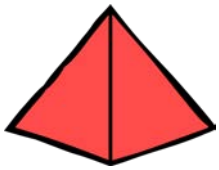 | | 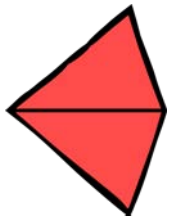 |

Turned a quarter turn anticlockwise.

Turned a quarter turn clockwise.

Turned a half turn anticlockwise.

© Primary Stars Education

# Describing turns

1 Describe the turns each time by circling the correct answer.

| | |
|---|---|
| 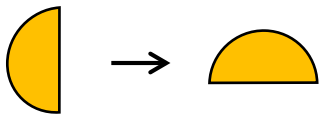 | The shape has made a **quarter** / **half** turn **clockwise** / **anticlockwise**. |
| 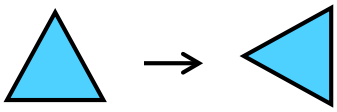 | The shape has made a **full** / **quarter** turn **clockwise** / **anticlockwise**. |
| 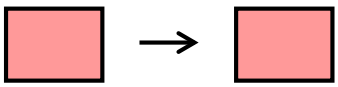 | The shape has made a **half** / **quarter** turn **clockwise** / **anticlockwise**. |
| 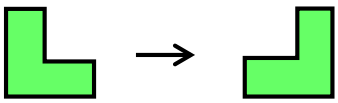 | The shape has made a **quarter** / **half** turn **clockwise** / **anticlockwise**. |

| | |
|---|---|
| 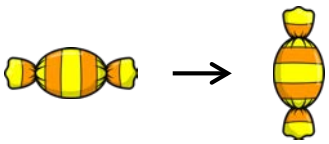 | The object has made a **quarter** / **half** turn **clockwise** / **anticlockwise**. |
| 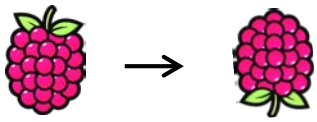 | The object has made a **half** / **full** turn **clockwise** / **anticlockwise**. |
| 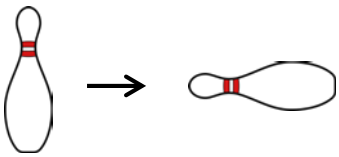 | The object has made a **full** / **quarter** turn **clockwise** / **anticlockwise**. |
| 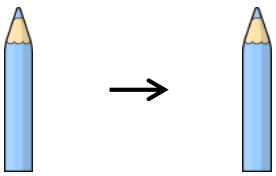 | The frame has made a **full** / **half** turn **clockwise** / **anticlockwise**. |

© Primary Stars Education

# Describing turns

1 Stick the descriptions in the correct place in the table.

| Before | Description | After |
|---|---|---|
| 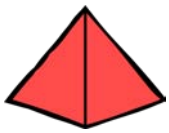 | | 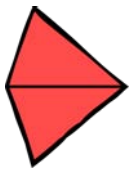 |
| 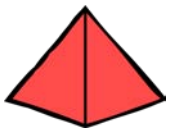 | | 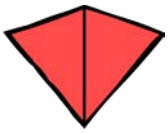 |
| 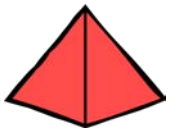 | | 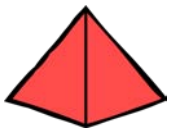 |
| 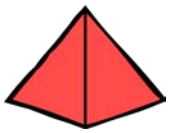 | | 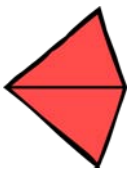 |

Turned a quarter turn anticlockwise.

Turned a full turn anticlockwise.

Turned a half turn clockwise.

Turned a quarter turn clockwise.

© Primary Stars Education

# Describing turns

1 Complete the sentences to describe the turns each time.

| | |
|---|---|
| 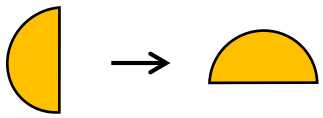 | The shape has made a _____ turn _____. |
| 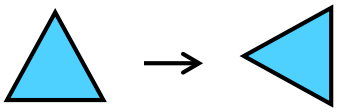 | The shape has made a _____ turn _____. |
| 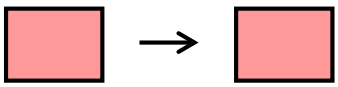 | The shape has made a _____ turn _____. |
| 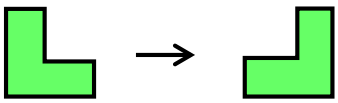 | The shape has made a _____ turn _____. |

| | |
|---|---|
| 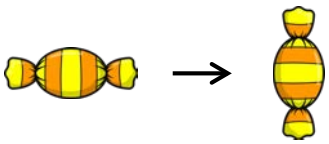 | The object has made a _____ turn _____. |
| 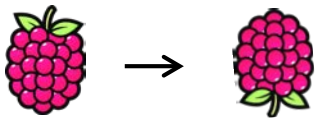 | The object has made a _____ turn _____. |
| 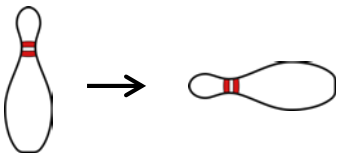 | The object has made a _____ turn _____. |
| 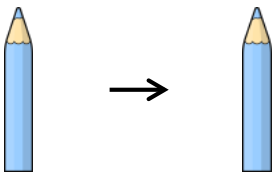 | The object has made a _____ turn _____. |

© Primary Stars Education

# Describing turns

1 Stick the descriptions in the correct place in the table.

| Before | Description | After |
|---|---|---|
| 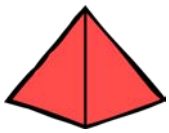 | | 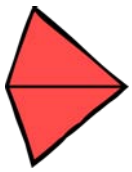 |
| 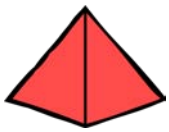 | | 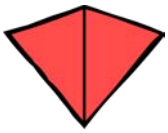 |
| 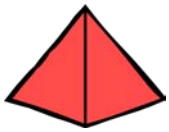 | | 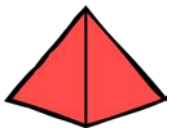 |
| 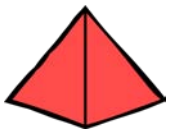 | | 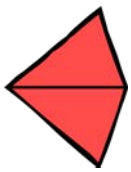 |

Turned a _____ turn anticlockwise.

Turned a full turn _____.

Turned a _____ turn clockwise.

Turned a quarter turn _____.

© Primary Stars Education

# Describing turns

1 Describe how the shapes and objects have been turned each time.

| | |
|---|---|
| 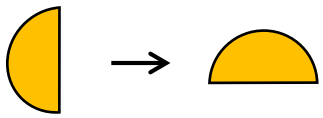 | |
| 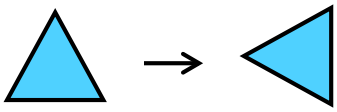 | |
| 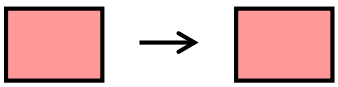 | |
| 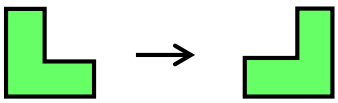 | |

| | |
|---|---|
| 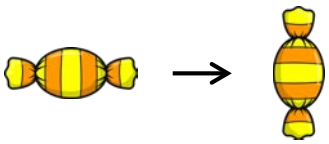 | |
| 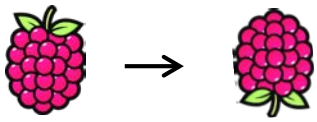 | |
| 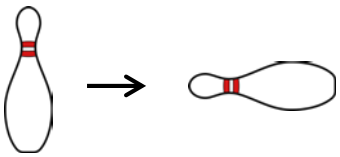 | |
| 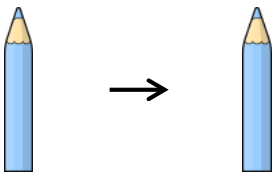 | |

© Primary Stars Education