TARGET To find unknown angles in triangles and quadrilaterals.

The sum of the angles in a triangle is 180°.

The sum of the angles in a quadrilateral is 360°.

A

Find the missing angles.

1 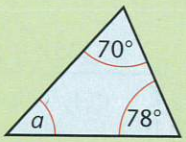

2 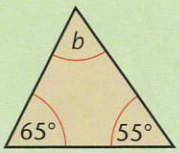

3 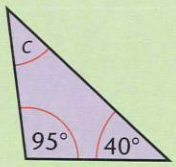

4 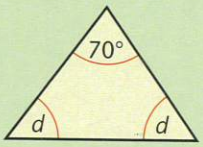

5 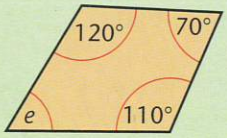

6 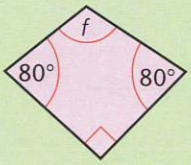

7 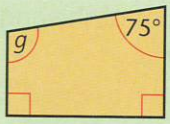

8 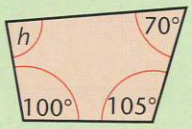

B

Find the missing angles.

1 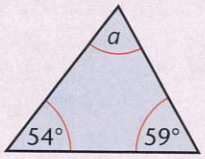

2 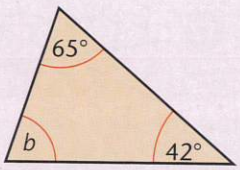

3 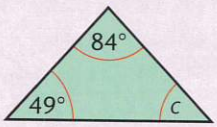

4 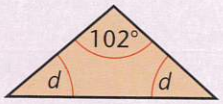

5 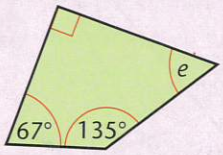

6 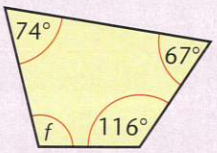

7 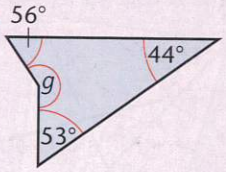

8 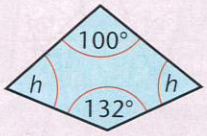

C

Calculate the missing angles.

1 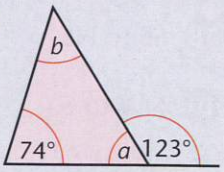

2 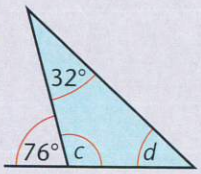

3 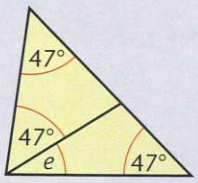

4 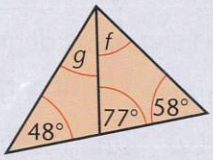

5 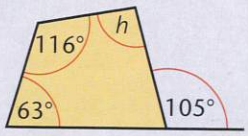

6 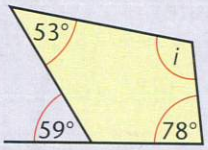

7 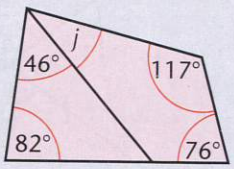

8 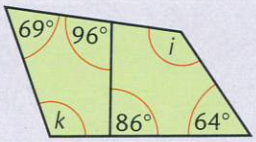